# Week 11, Day 5

## Investigate area and perimeter

**Each day covers one maths topic. It should take you about 1 hour or just a little more.**

1.

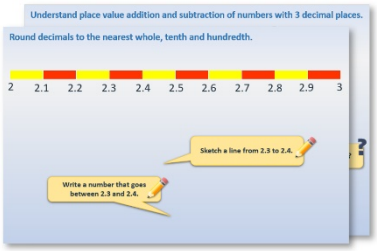

Start by reading through the **Learning Reminders**. They come from our *PowerPoint* slides.

---

2.

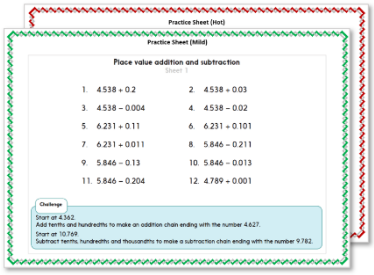

Tackle the questions on the **Practice Sheet**. There might be a choice of either Mild (easier) or Hot (harder)! Check the answers.

---

3.

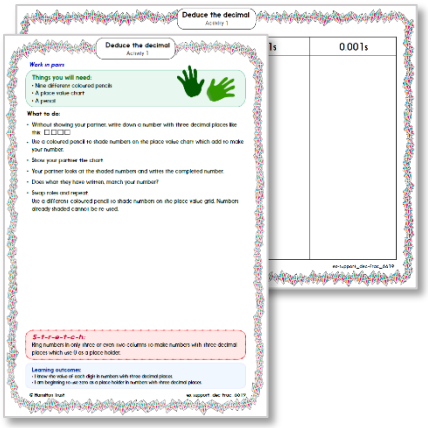

Finding it tricky? That's OK… have a go with a grown-up at **A Bit Stuck?**

---

4. Have I mastered the topic? A few questions to **Check your understanding**. Fold the page to hide the answers!

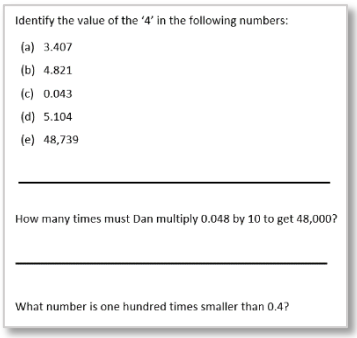
Identify the value of the '4' in the following numbers:

(a) 3.407
(b) 4.821
(c) 0.043
(d) 5.104
(e) 48,739

How many times must Dan multiply 0.048 by 10 to get 48,000?

What number is one hundred times smaller than 0.4?

© Hamilton Trust

# Learning Reminders

## Investigate area and perimeter.

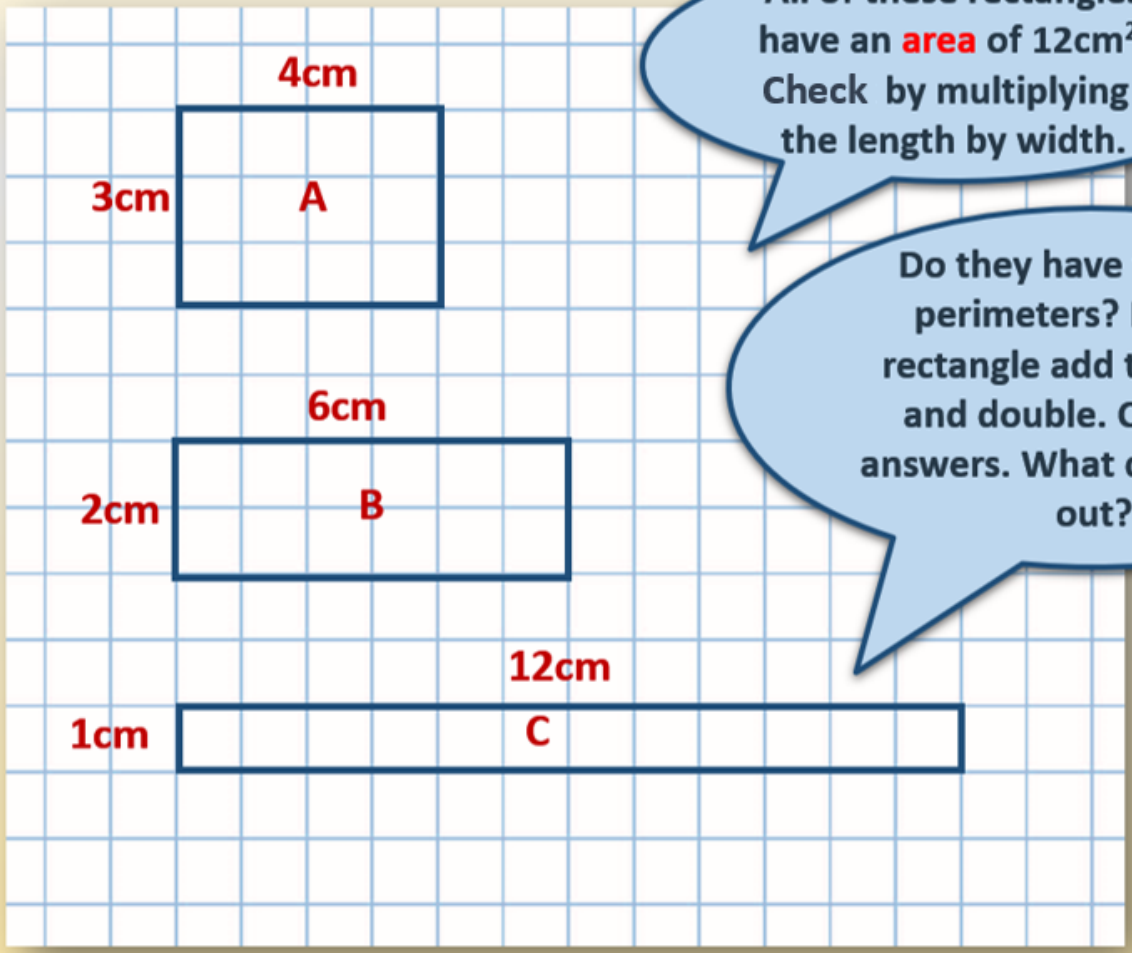


All of these rectangles have an **area** of $12cm^2$. Check by multiplying the length by width.

Do they have the same perimeters? For each rectangle add the 2 sides and double. Check the answers. What did you find out?

**Answers**

A 14cm
B 16cm
C 26cm

© Hamilton Trust

# Learning Reminders

## Investigate area and perimeter.

| Length of side | Area | Perimeter |
|---|---|---|
| 1cm | $1cm^2$ | 4cm |
| 2cm | $4cm^2$ | 8cm |
| 3cm | $9cm^2$ | 12cm |
| 4cm | $16cm^2$ | 16cm |
| 5cm | $25cm^2$ | 20cm |

Kaya and Marley drew **squares** on cm squared paper and recorded the area and perimeter.

If they drew squares with sides 6cm and 7cm can you predict the area and the perimeter of each?

Hint 1:
The area of these are all square numbers!

Hint 2:
The perimeters look like the 4 times table!

**Answers**

6cm: The area would be $36cm^2$ and the perimeter 24cm.
7cm: The area would be $49cm^2$ and the perimeter 28cm.

© Hamilton Trust

# Practice Sheet Mild
## Area and perimeter

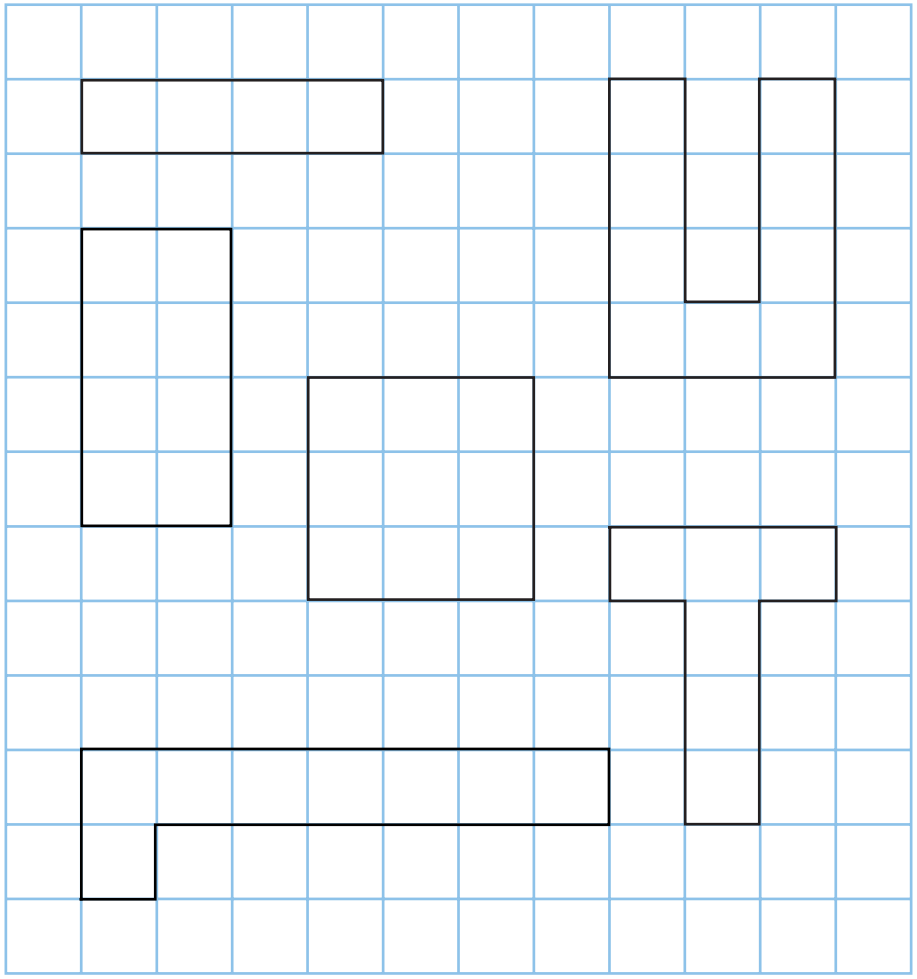

Label each shape with a letter A to F to describe its area and perimeter.

A Area: 9cm$^2$
Perimeter: 20cm

B Area: 8cm$^2$
Perimeter: 18cm

C Area: 4cm$^2$
Perimeter: 10cm

D Area: 9cm$^2$
Perimeter: 12cm

E Area: 6cm$^2$
Perimeter: 14cm

F Area: 8cm$^2$
Perimeter: 12cm

© Hamilton Trust

# Practice Sheet Mild

## Area and perimeter

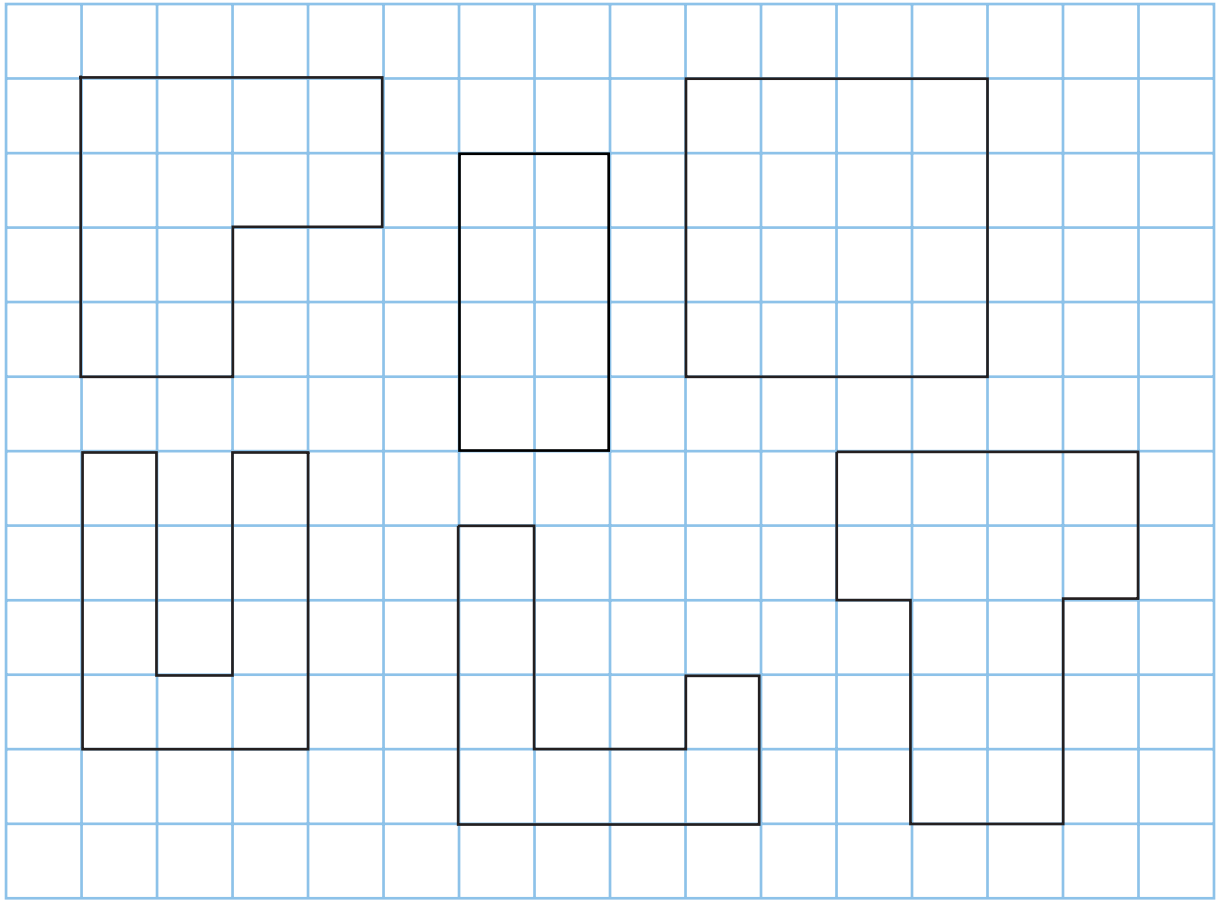

Label each shape with a letter A to F to describe its area and perimeter.

A Area: 8cm²
Perimeter: 18cm

B Area: 12cm²
Perimeter: 16cm

C Area: 8cm²
Perimeter: 12cm

D Area: 14cm²
Perimeter: 18cm

E Area: 16cm²
Perimeter: 16cm

F Area: 9cm²
Perimeter: 20cm

© Hamilton Trust

# Practice Sheet Hot

## Area and perimeter

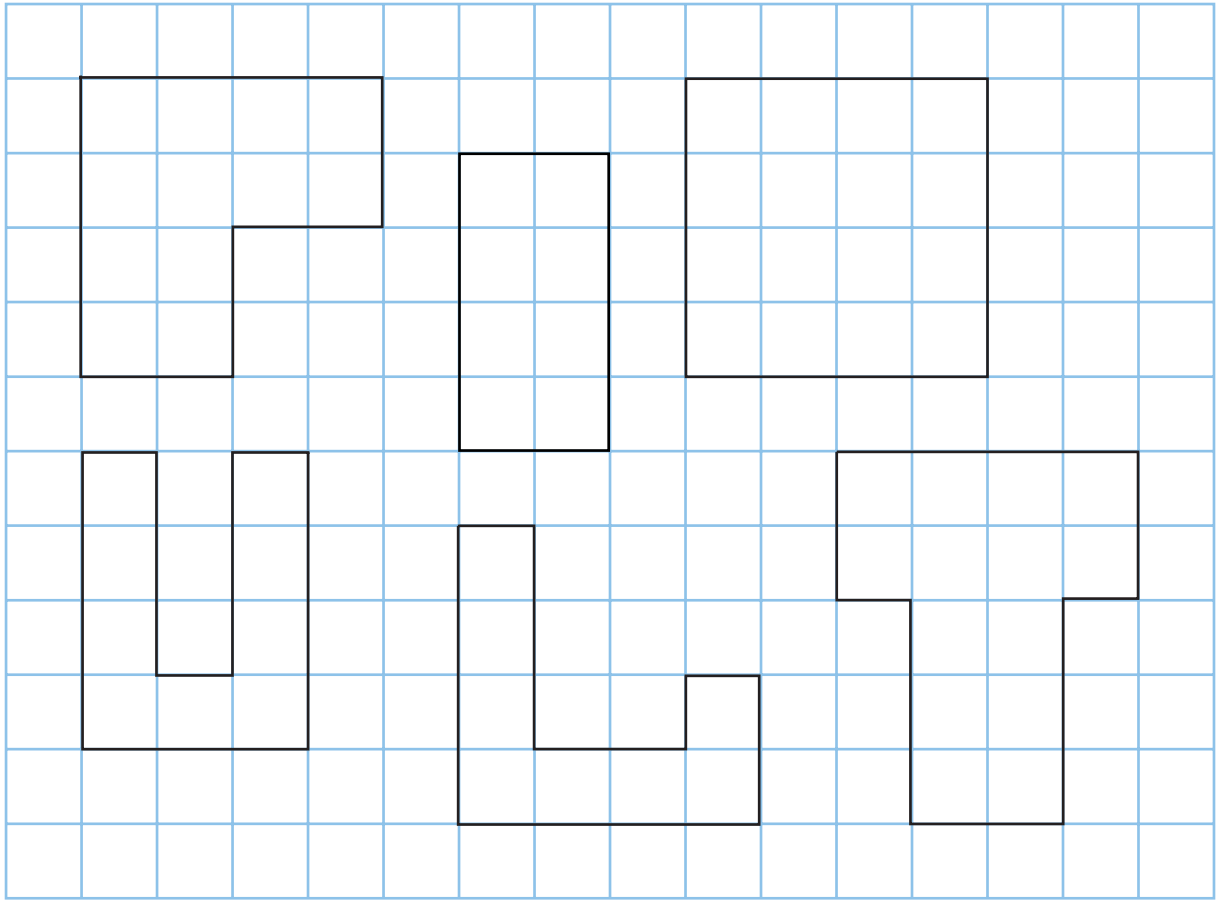

Label each shape with a letter A to F to describe its area and perimeter.

A Area: 8cm²
Perimeter: 18cm

B Area: 12cm²
Perimeter: 16cm

C Area: 8cm²
Perimeter: 12cm

D Area: 14cm²
Perimeter: 18cm

E Area: 16cm²
Perimeter: 16cm

F Area: 9cm²
Perimeter: 20cm

© Hamilton Trust

# Practice Sheet Hot

## Area and perimeter

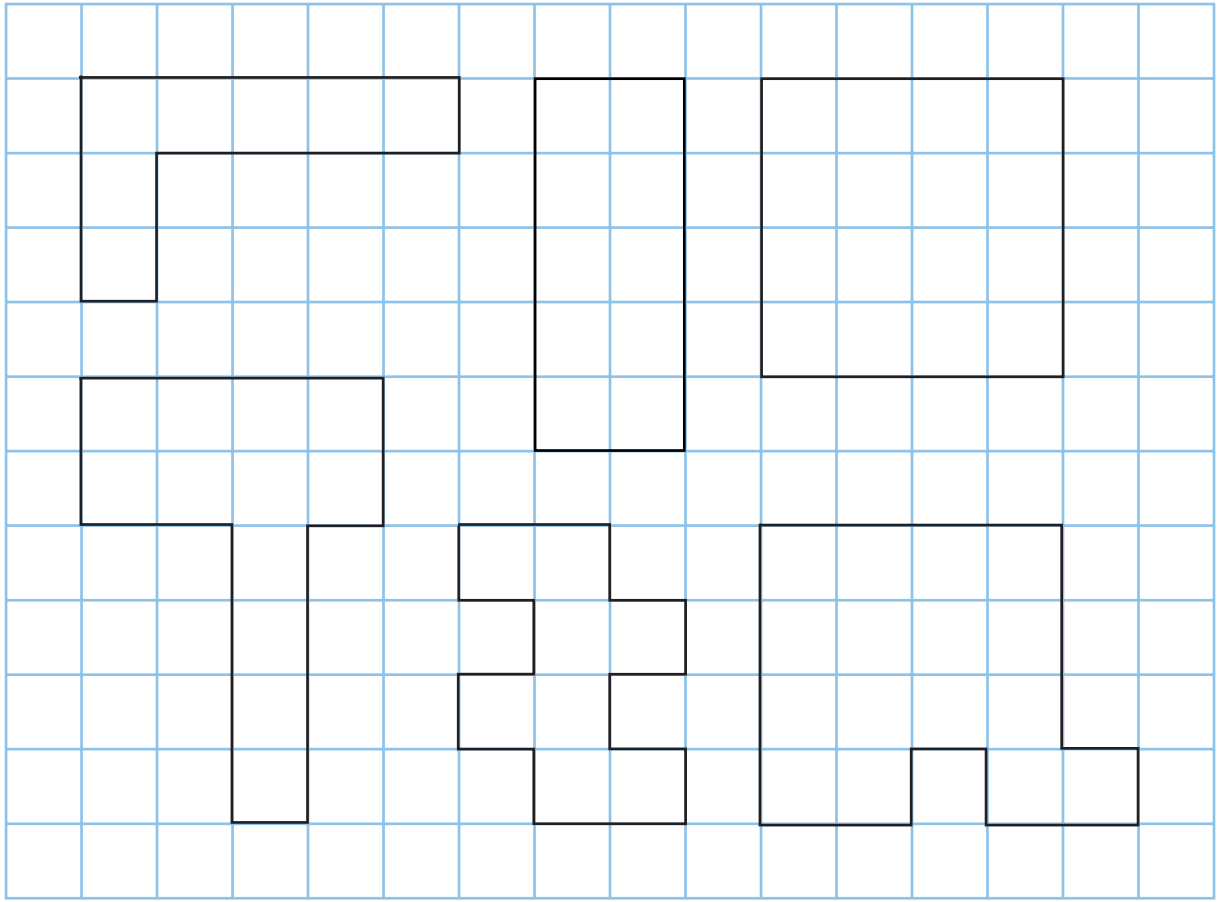

Label each shape with a letter A to F to describe its area and perimeter.

A Area: $10cm^2$
Perimeter: 14cm

B Area: $8cm^2$
Perimeter: 18cm

C Area: $16cm^2$
Perimeter: 20cm

D Area: $16cm^2$
Perimeter: 16cm

E Area: $12cm^2$
Perimeter: 20cm

F Area: $7cm^2$
Perimeter: 16cm

© Hamilton Trust

# Practice Sheets Answers

## Area and perimeter (mild)

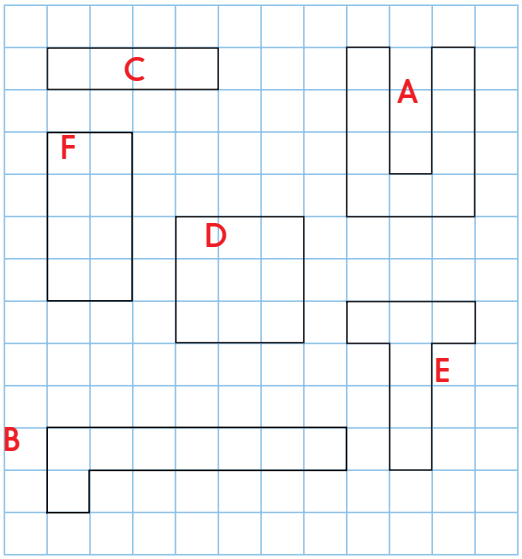


A — Area: 9cm²
Perimeter: 20cm

B — Area: 8cm²
Perimeter: 18cm

C — Area: 4cm²
Perimeter: 10cm

D — Area: 9cm²
Perimeter: 12cm

E — Area: 6cm²
Perimeter: 14cm

F — Area: 8cm²
Perimeter: 12cm

## Area and perimeter (mild)

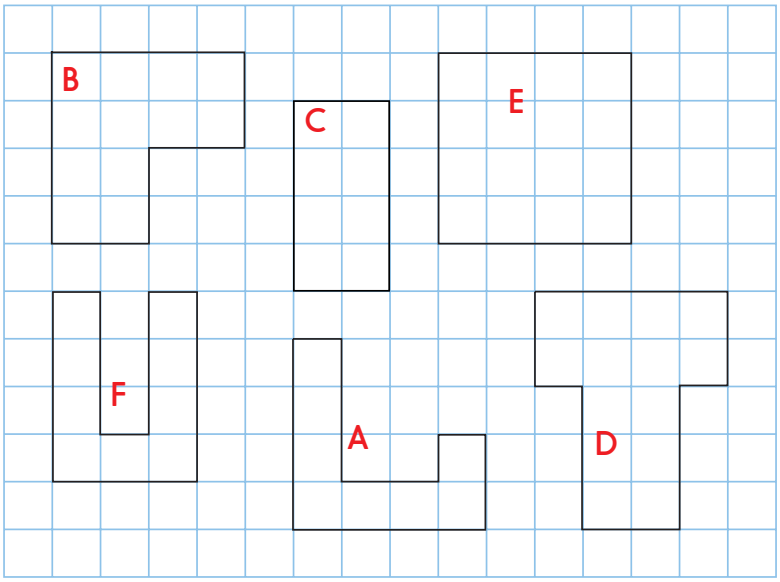


A — Area: 8cm²
Perimeter: 18cm

B — Area: 12cm²
Perimeter: 16cm

C — Area: 8cm²
Perimeter: 12cm

D — Area: 14cm²
Perimeter: 18cm

E — Area: 16cm²
Perimeter: 16cm

F — Area: 9cm²
Perimeter: 20cm

© Hamilton Trust

# Practice Sheets Answers

## Area and perimeter (hot)

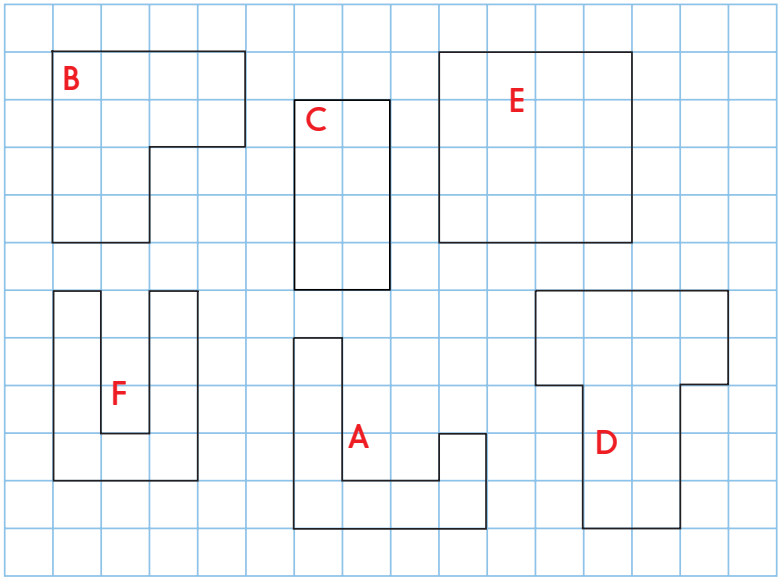


A Area: 8cm²
Perimeter: 18cm

B Area: 12cm²
Perimeter: 16cm

C Area: 8cm²
Perimeter: 12cm

D Area: 14cm²
Perimeter: 18cm

E Area: 16cm²
Perimeter: 16cm

F Area: 9cm²
Perimeter: 20cm

## Area and perimeter (hot)

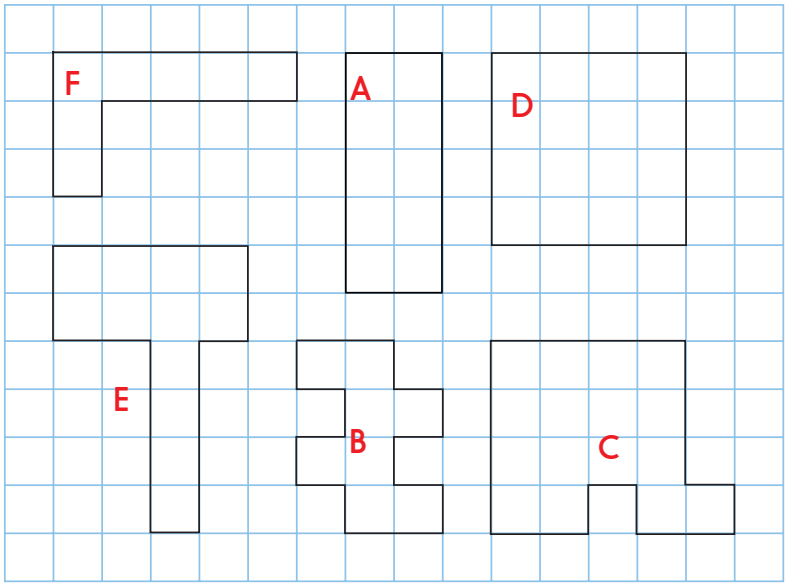


A Area: 10cm²
Perimeter: 14cm

B Area: 8cm²
Perimeter: 18cm

C Area: 16cm²
Perimeter: 20cm

D Area: 16cm²
Perimeter: 16cm

E Area: 12cm²
Perimeter: 20cm

F Area: 7cm²
Perimeter: 16cm

© Hamilton Trust

# A Bit Stuck?
## Area and perimeter of squares

**You will need:**

- ruler and pencil
- $cm^2$ paper

Accurately draw the following pairs of rectangles using the lines of the squared paper.

Find the area and perimeter of each rectangle.

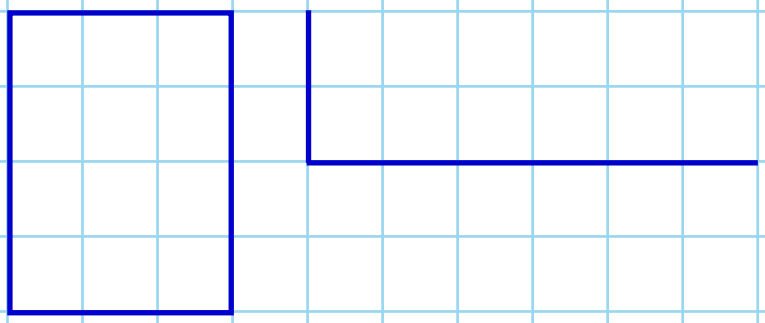

**Pair A**

4cm by 3cm

2cm by 6cm

**Pair B**

4cm by 4cm

2cm by 8cm

**Pair C**

3cm by 6cm

2cm by 9cm

**Answers:**
Pair A – Area of each 12cm², perimeters 14cm and 16cm.
Pair B – Area of each 16cm², perimeters 16cm and 20cm.
Pair C – Area of each 18cm², perimeters 18cm and 22cm.

© Hamilton Trust

# A Bit Stuck?
## Area and perimeter of squares

© Hamilton Trust

# Check your understanding

***Questions***

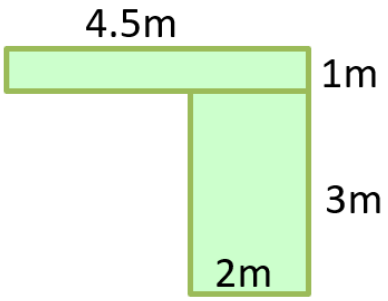

The sketch below shows the plan of a strip of garden which is 4.5 metres long and 1 metre wide. A second strip runs at right angles to it and is 3 metres long and 2 metres wide.

How many metres of fence are required to fence it all in?

---

Draw a rectangle (side lengths a whole number of cm) with an area of $20cm^2$.

Now draw another rectangle with the *same area*, that has a *different perimeter*.

© Hamilton Trust

# Check your understanding

***Answers***

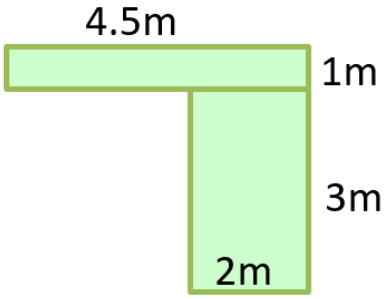

The sketch below shows the plan of a strip of garden which is 4.5 metres long and 1 metre wide. A second strip runs at right angles to it and is 3 metres long and 2 metres wide.

How many metres of fence are required to fence it all in?

17m of fencing is needed. An answer of 21m suggests child has found and added the perimeters of each rectangle and failed to take account of the length where the strips join.

---

Draw a rectangle (side lengths a whole number of cm) with an area of 20cm$^2$.

Now draw another rectangle with the *same area*, that has a *different perimeter*.

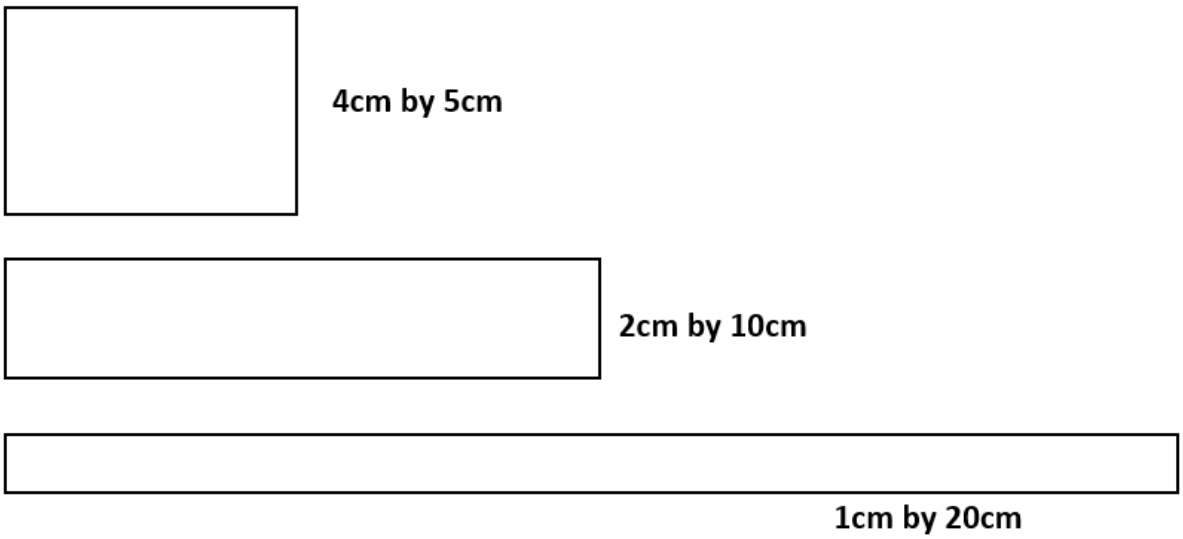

See diagrams below (NB not to scale) these each have an area of 20cm$^2$. The perimeters are 18cm, 24cm and 42cm respectively.

© Hamilton Trust